Physics in flight

Draw a free body diagram of the following scenarios:		Are the forces balanced or unbalanced? Explain:
A haul truck has driven down to the mine and is waiting to be filled. 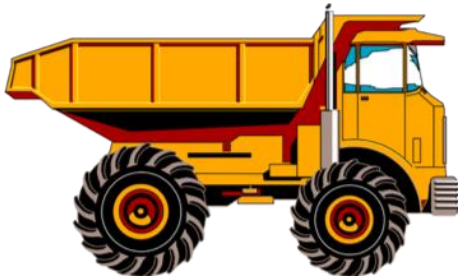		
A haul truck has been filled with rock and coal. It is accelerating to drive out of the mine. 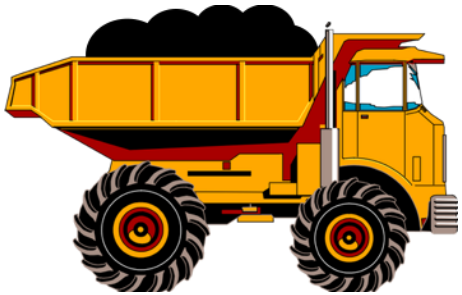		

Draw a free body diagram of the following scenarios:		Are the forces balanced or unbalanced? Explain:
A drone is being deployed to survey an area being rehabilitated. 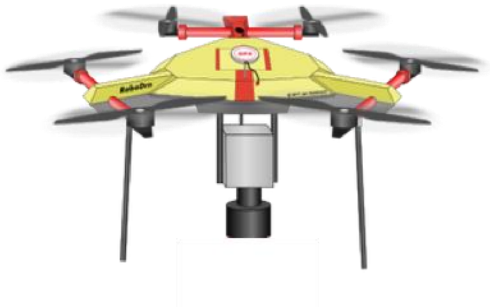		
A paper plane is being thrown in a paper plane competition 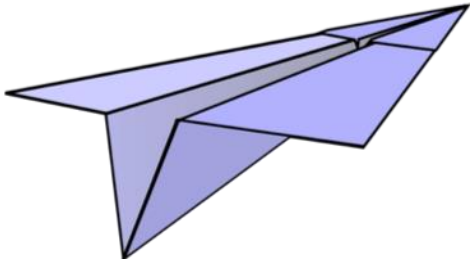		
When considering the free body diagrams for airplanes and drones, what is the main difference between the forces?		